Australian Government
Great Barrier Reef Marine Park Authority

Reef Authority

Challenge Activities

Predator vs. Prey

Select one of the predator-prey relationships below and describe, or draw a diagram to show:

a) How the predator "attacks" its prey
b) How the prey avoids being attacked

Predator			Prey	
Shark	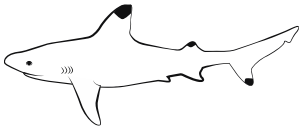	→	Fish	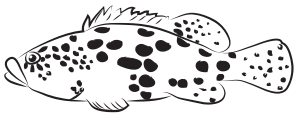
Lionfish	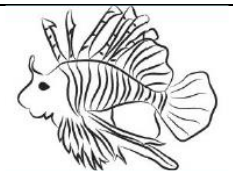	→	Crab	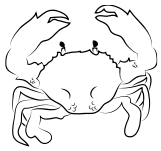
Box Jellyfish	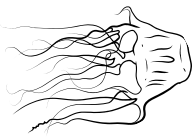	→	Prawn	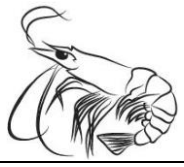
Cone Snail	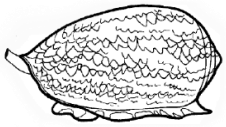	→	Fish	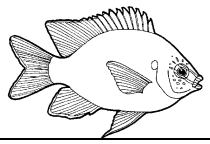
a) Predator attacking prey			b) Prey avoiding an attack	